Missing Numbers

Fill in the missing numbers from these sections of hundred squares.

14	15		17
	25	26	

83		85	86
93			96

36	37	
		48
56	57	58

		10
18	19	20
28	29	

Fill in the missing numbers in these number lines.

0 1 2 3 ☐ 5 6 7 ☐ 9 10 11 12 ☐ 14 15

16 18 20 ☐ 24 26 ☐ 30 32 ☐ 36

10 15 20 ☐ 30 35 40 ☐ ☐ 55 60 65 70 75 80

85 86 87 ☐ 89 90 ☐ 92 93 94 95 96 ☐ 98 99 100

40 41 42 ☐ 44 45 46 47 48 49 ☐ 51 ☐ 53 54 55 56 57 58 59 60

Missing Numbers - Answers

Fill in the missing numbers from these sections of hundred squares.

14	15	16	17
24	25	26	27

83	84	85	86
93	94	95	96

36	37	38
46	47	48
56	57	58

8	9	10
18	19	20
28	29	30

Fill in the missing numbers in these number lines.

0 1 2 3 **4** 5 6 7 **8** 9 10 11 12 **13** 14 15

16 18 20 **22** 24 26 **28** 30 32 **34** 36

10 15 20 **25** 30 35 40 **45** **50** 55 60 65 70 75 80

85 86 87 **88** 89 90 **91** 92 93 94 95 96 **97** 98 99 100

40 41 42 **43** 44 45 46 47 48 49 **50** 51 **52** 53 54 55 56 57 58 59 60