Monday 20th April 2020

LI

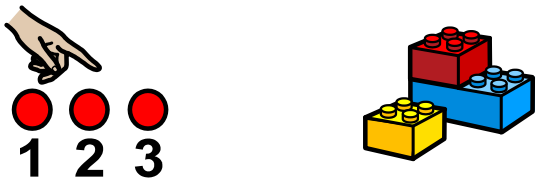

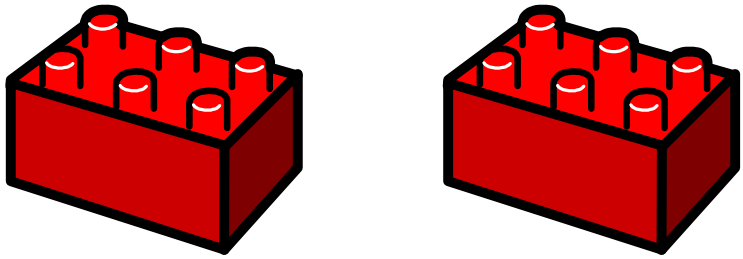

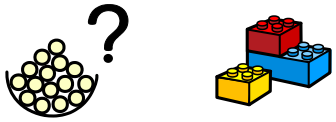

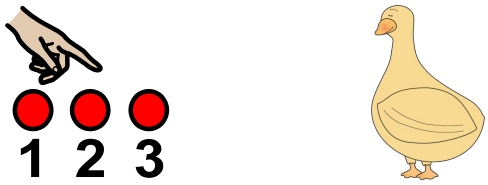

1 2 3

Count the legos.

How many legos?

2	3

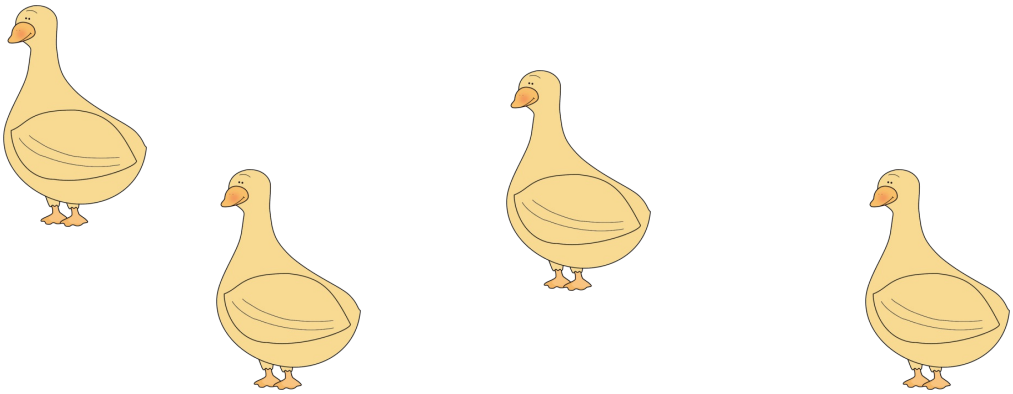

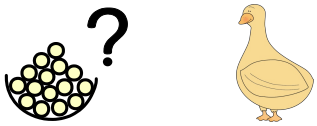

1 2 3

Count the ducks.

How many ducks?

6	4

L2

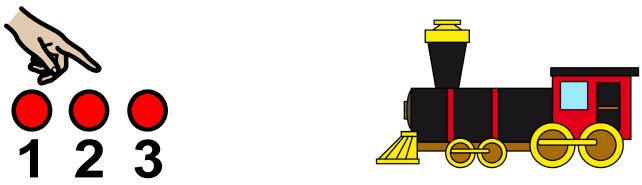

Count the trains.

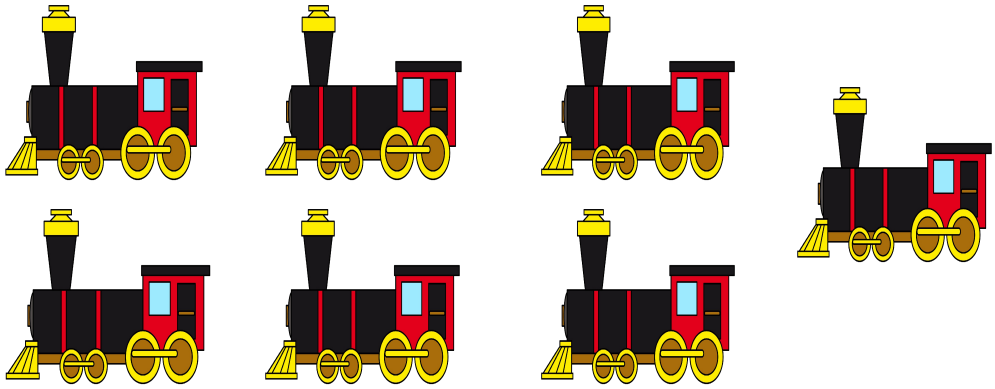

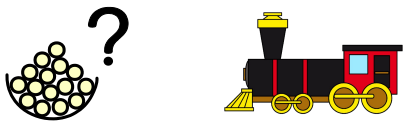

How many trains?

5	7

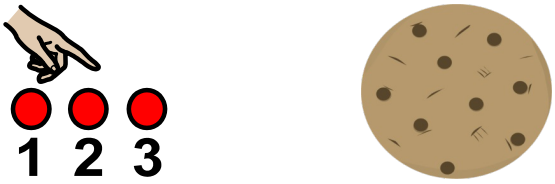

Count the cookies.

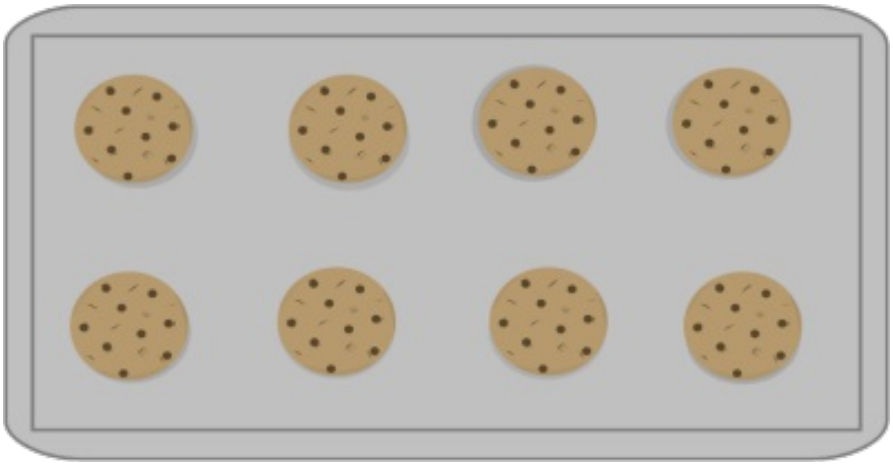

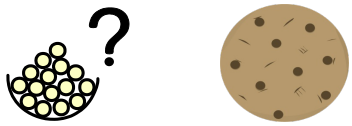

How many cookies?

8	10

L3

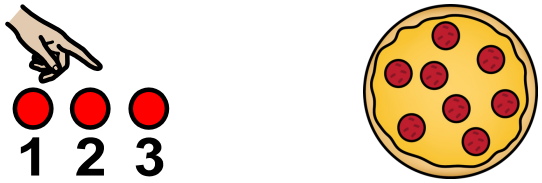

Count the pizzas.

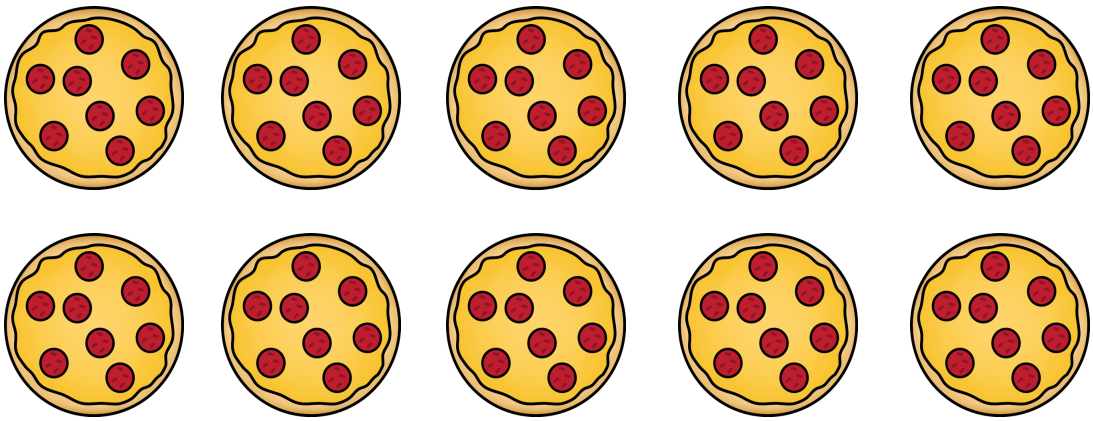

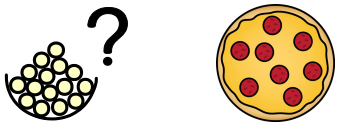

How many pizzas?

8	10

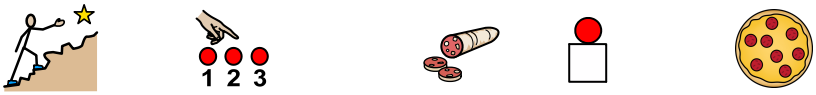

Challenge: Count the pepperoni on the pizzas.

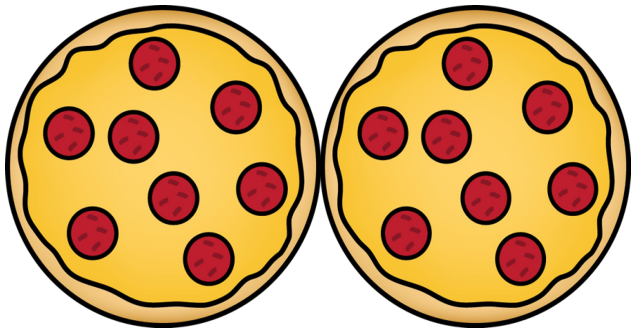

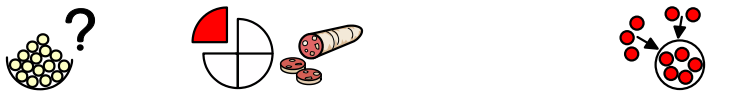

How many pieces of pepperoni are there altogether?

16	10

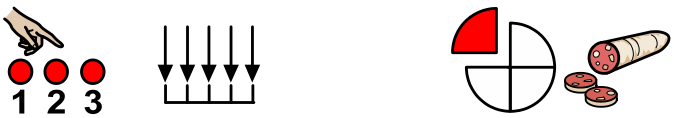

To work this out, count all the pieces of pepperoni.