26.02.20

LO: To draw a pictogram

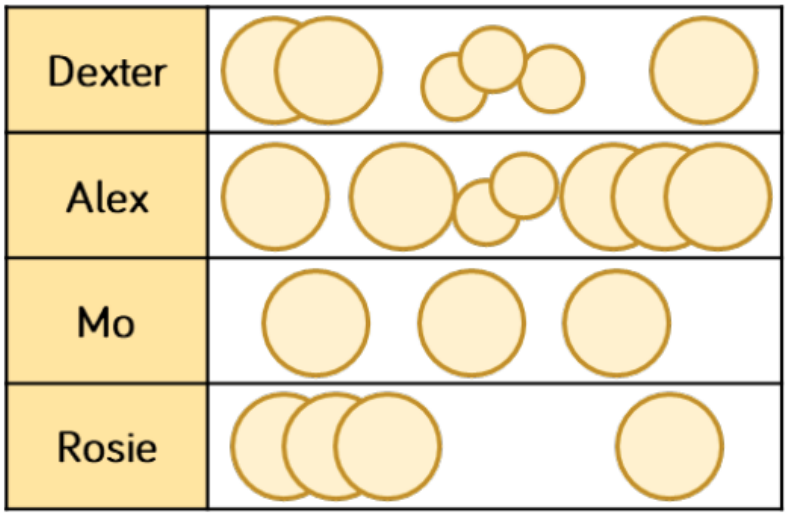

. Adam has drawn this pictogram:

Level 2

How can he improve his pictogram? Write some suggestions.

This pictogram shows the number of ice cream flavours sold.
Can you use the clues below to complete the pictogram accurately?

Level 3

- *More caramel was sold than bubblegum*
- *Less caramel was sold than strawberry*
- *Mint was the most popular flavour*
- *Vanilla was the least popular flavour.*

Flavour	= 1 ice cream	Total
Strawberry		
Vanilla		
Chocolate		
Mint		
Caramel		
Bubblegum		4

Can you find more than one way to complete the pictogram?

26.02.20

LO: To draw a pictogram

Complete the missing parts on this pictogram

Hair Colour		Total
Black	○ ○ ○ ○ ○	5
Blonde	○ ○ ○ ○ ○ ○ ○	
Brown		9
Ginger	○ ○ ○ ○	4

Key

○ = 1 person

Use the information given to complete the pictograms below.

Carl scored 4 goals.

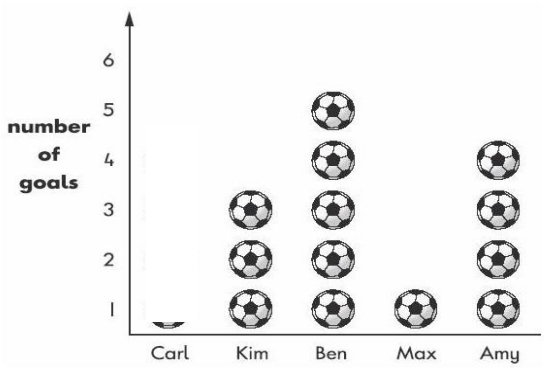

The same amount of apples were eaten as grapes

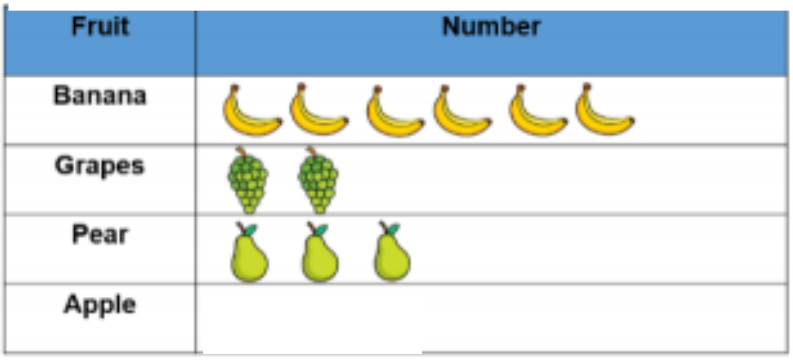

Use the tally chart to complete the pictogram

Fruit	Tally
Banana	𝍸 |
Grape	||||
Pear	𝍸 |||
Apple	|||

Fruit	
Banana	
Grape	
Pear	
Apple	○ ○ ○

Key

○ = ____

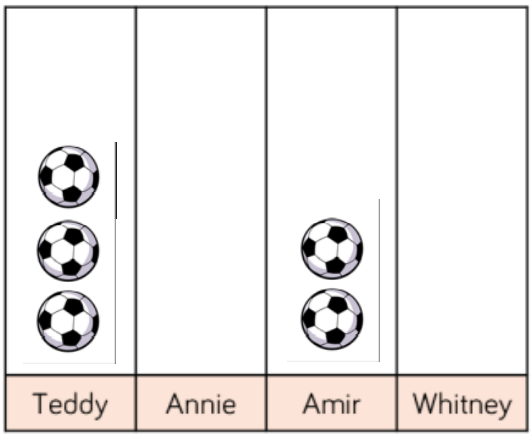

Complete the pictogram to work out how many goals Whitney scored.

Annie scored one less goal than Amir.
Whitney scored the same as Annie and Teddy in total.

How many did Whitney score? _____

26.02.20

LO: To draw a pictogram