Mrs W's Maths 21
Perimeter of rectangles part 1

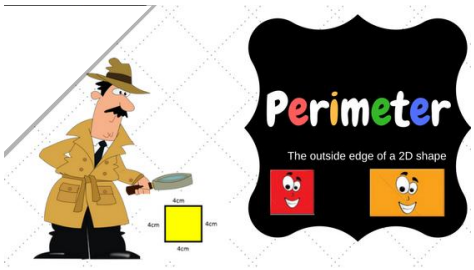


*REMEMBER **perimeter** is the distance around the edge of a 2D shape. We can find it by adding up the lengths of all the sides.*

1 Work out the perimeter of these rectangles

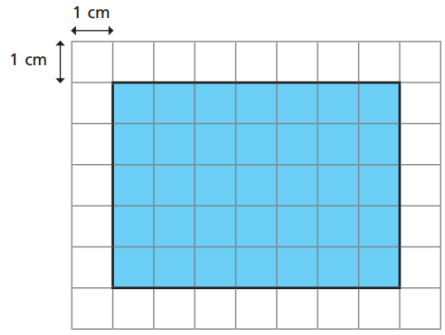


☐ cm + ☐ cm + ☐ cm + ☐ cm = ☐ cm

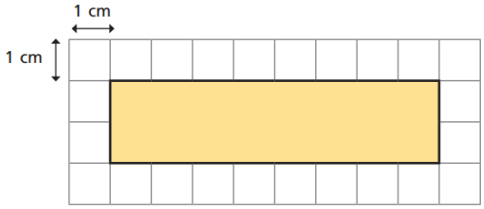


☐ cm + ☐ cm + ☐ cm + ☐ cm = ☐ cm

2 Work out the perimeter of these rectangles

a)

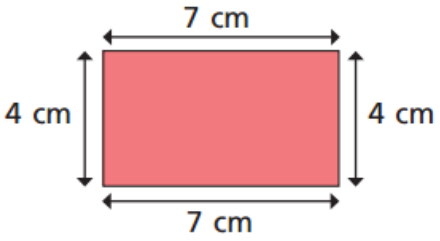


b)

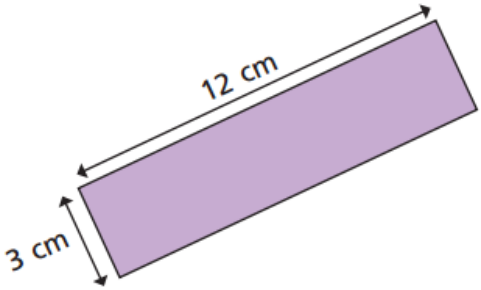


c)

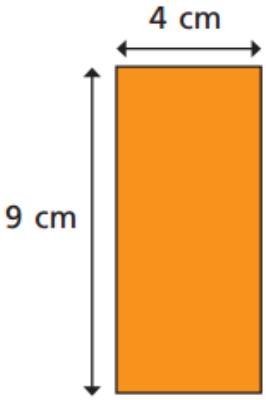


d)

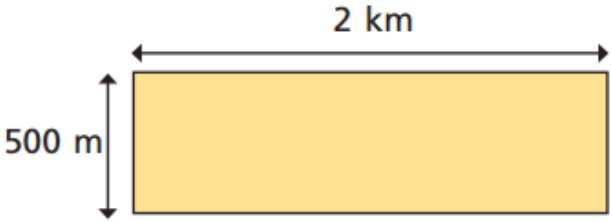