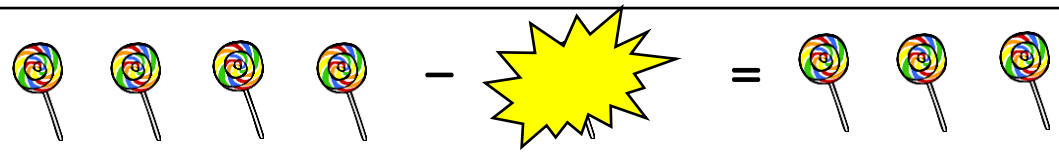

Can you solve the missing number questions?

4 - ____ = 3

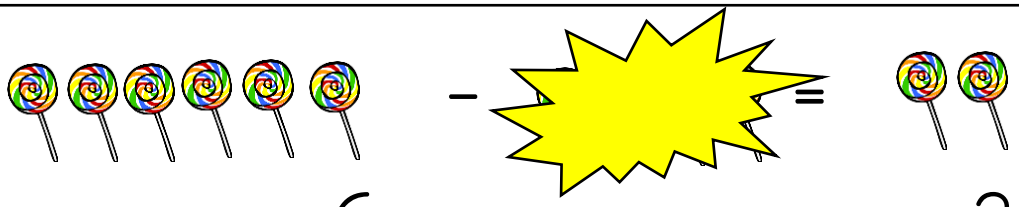

6 - ____ = 2

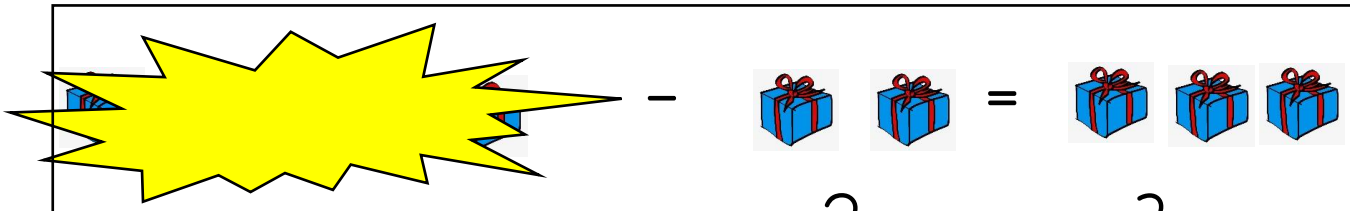

____ - 2 = 3

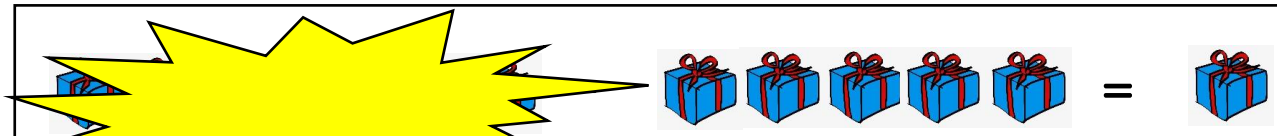

____ - 5 = 1

10 - ___ = 7 70 - ___ = 30 51 - ___ = 27	**Example:** 8 - ___ = 5 8 – 5 = 3 8 – 3 = 5
____ - 4 = 5 ____ - 30 = 10 ____ - 43 = 26	**Example:** ___ - 6 = 9 9 + 6 = 15 15 - 6 = 9